TACTICS 101

FIND the STALEMATES

WHITE TO MOVE (7)

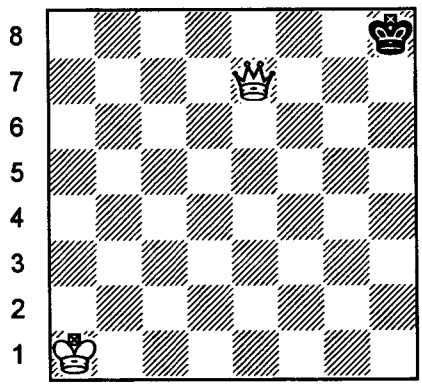

❶ a b c d e f g h

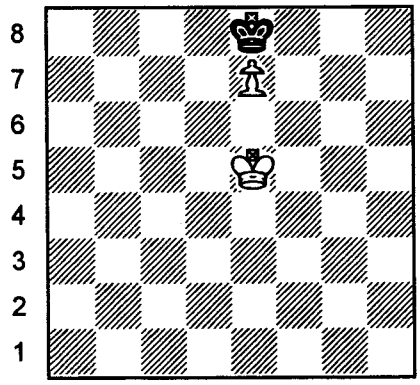

❷ a b c d e f g h

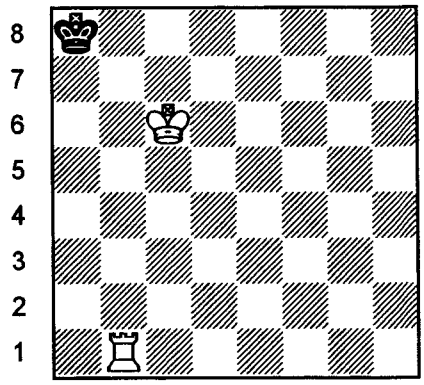

❸ a b c d e f g h

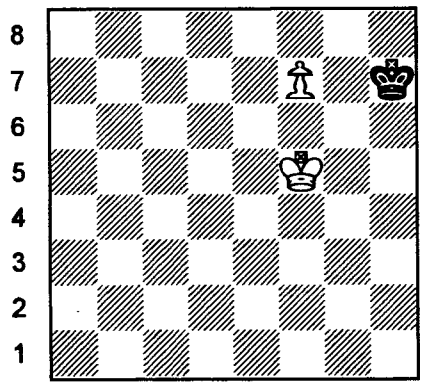

❹ a b c d e f g h

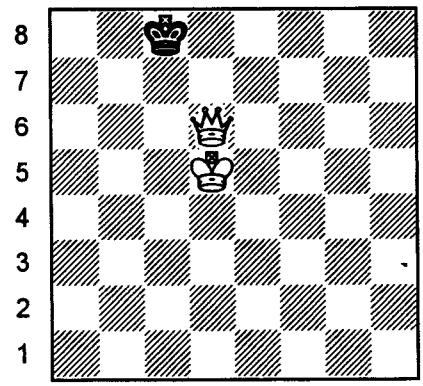

❺ a b c d e f g h

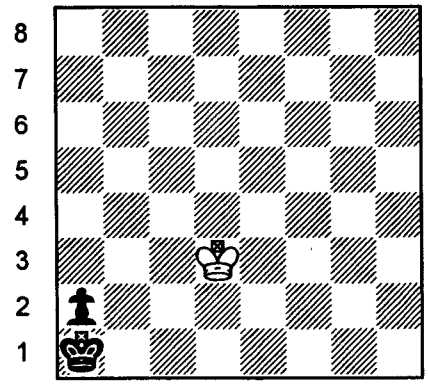

❻ a b c d e f g h

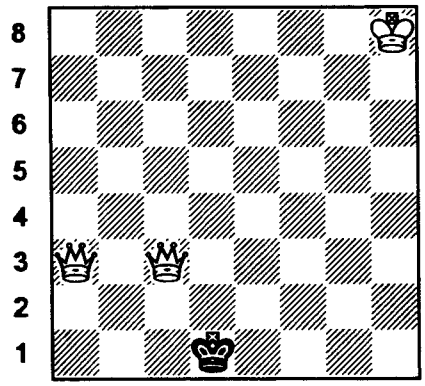

❼ a b c d e f g h

FIND 4 STALEMATES

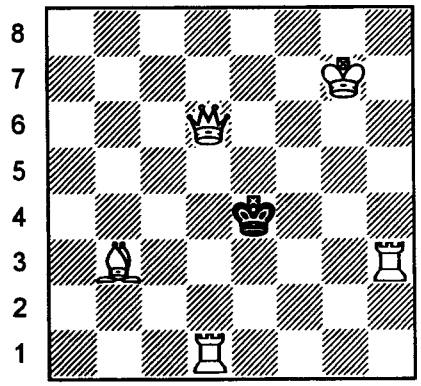

❽ a b c d e f g h

FIND 6 STALEMATES

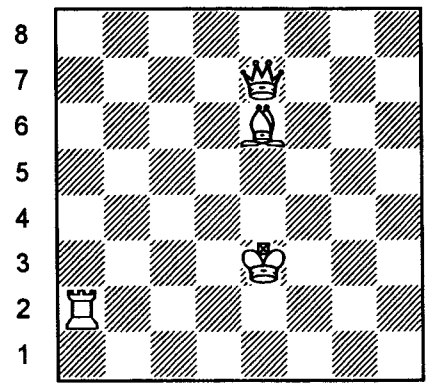

❾ a b c d e f g h

FIND ALL THE SQUARES WHERE A BLACK KING WOULD BE IN STALEMATE.